Draw what the shape would look like after the turn:

1.	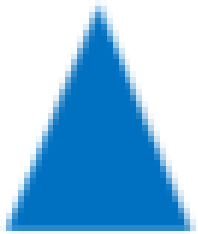	After a quarter turn	1.
2.	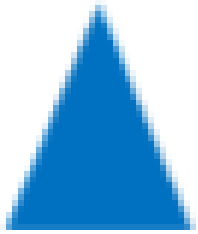	After a half turn	2.
3.	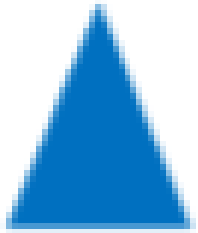	After a three quarter turn	3.
4.	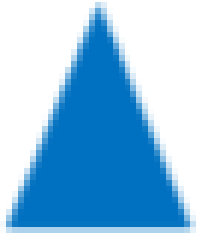	After a full turn	4.