Counting song to 100.

https://www.youtube.com/watch?v=e0dJWfQHF8Y&safe=true

We have learnt about numbers to 10.

We have learnt about numbers to 20.

We have learnt about numbers to 50.

So now we are doing numbers to 100!

Missing Numbers

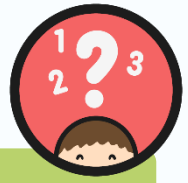

Let’s count to 100…

1	2	3	4	5	6	7	8	9	10
11	12	13	14	15	16	17	18	19	20
21	22	23	24	25	26	27	28	29	30
31	32	33	34	35	36	37	38	39	40
41	42	43	44	45	46	47	48	49	50
51	52	53	54	55	56	57	58	59	60
61	62	63	64	65	66	67	68	69	70
71	72	73	74	75	76	77	78	79	80
81	82	83	84	85	86	87	88	89	90
91	92	93	94	95	96	97	98	99	100

Missing Numbers

Uh oh! Some of the numbers have gone missing!

1	2	3	4	5		7	8	9	10
11		13	14	15	16	17	18	19	20
21	22	23		25	26	27		29	30
31	32	33	34	35	36		38	39	40
41	42		44	45	46	47	48	49	50
51	52	53	54	55	56	57	58		60
61	62	63	64		66	67	68	69	70
71		73	74	75	76	77	78	79	80
	82	83	84	85	86	87	88	89	
91	92	93	94	95		97	98	99	100

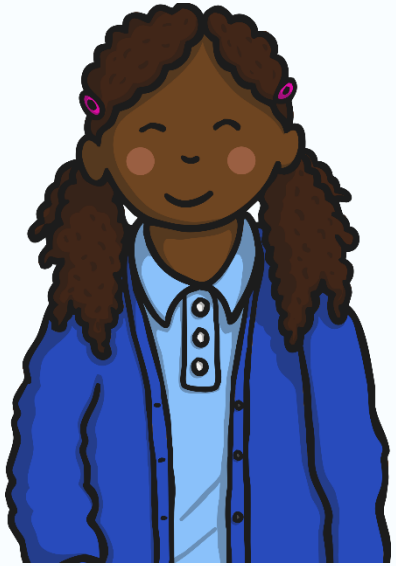

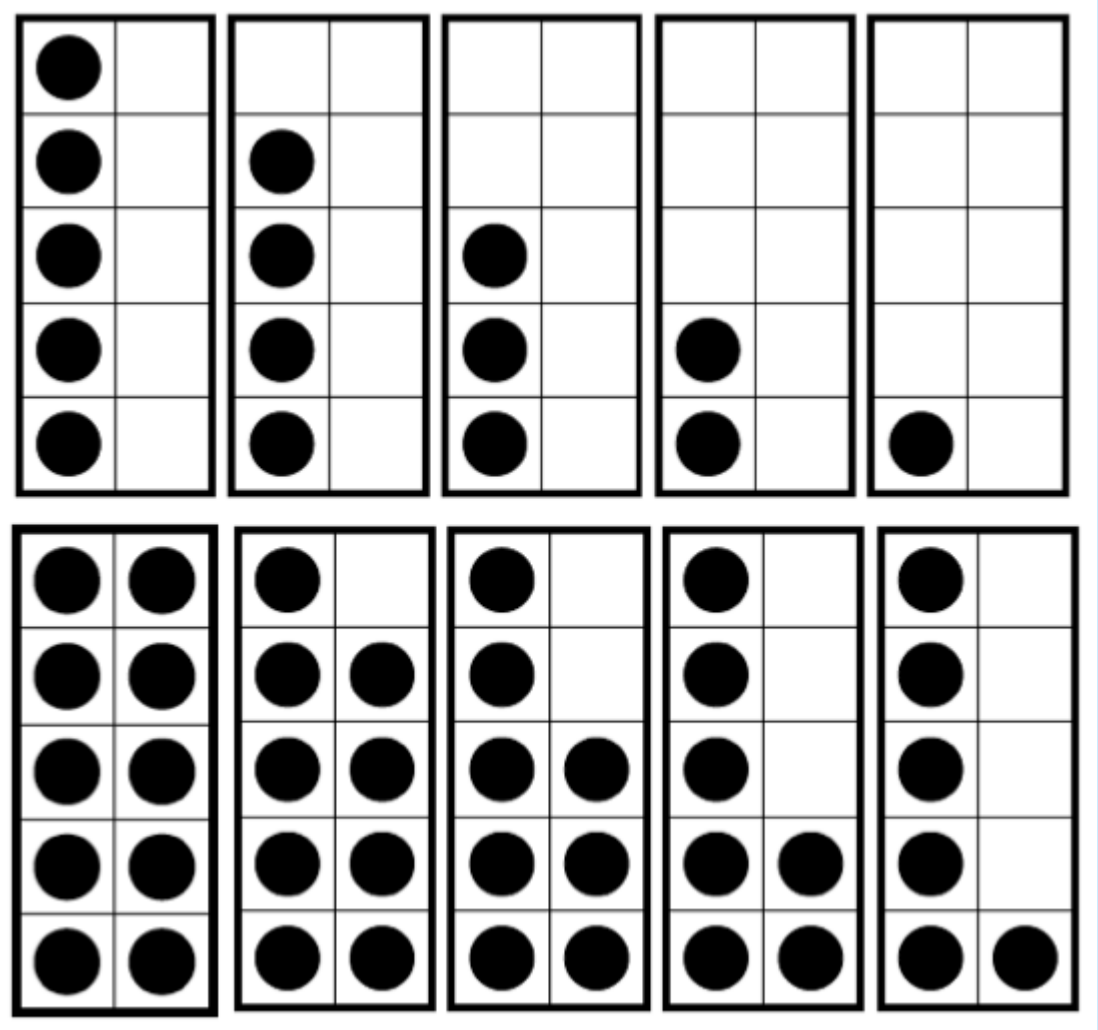

Can you count to 100 to find the missing numbers?

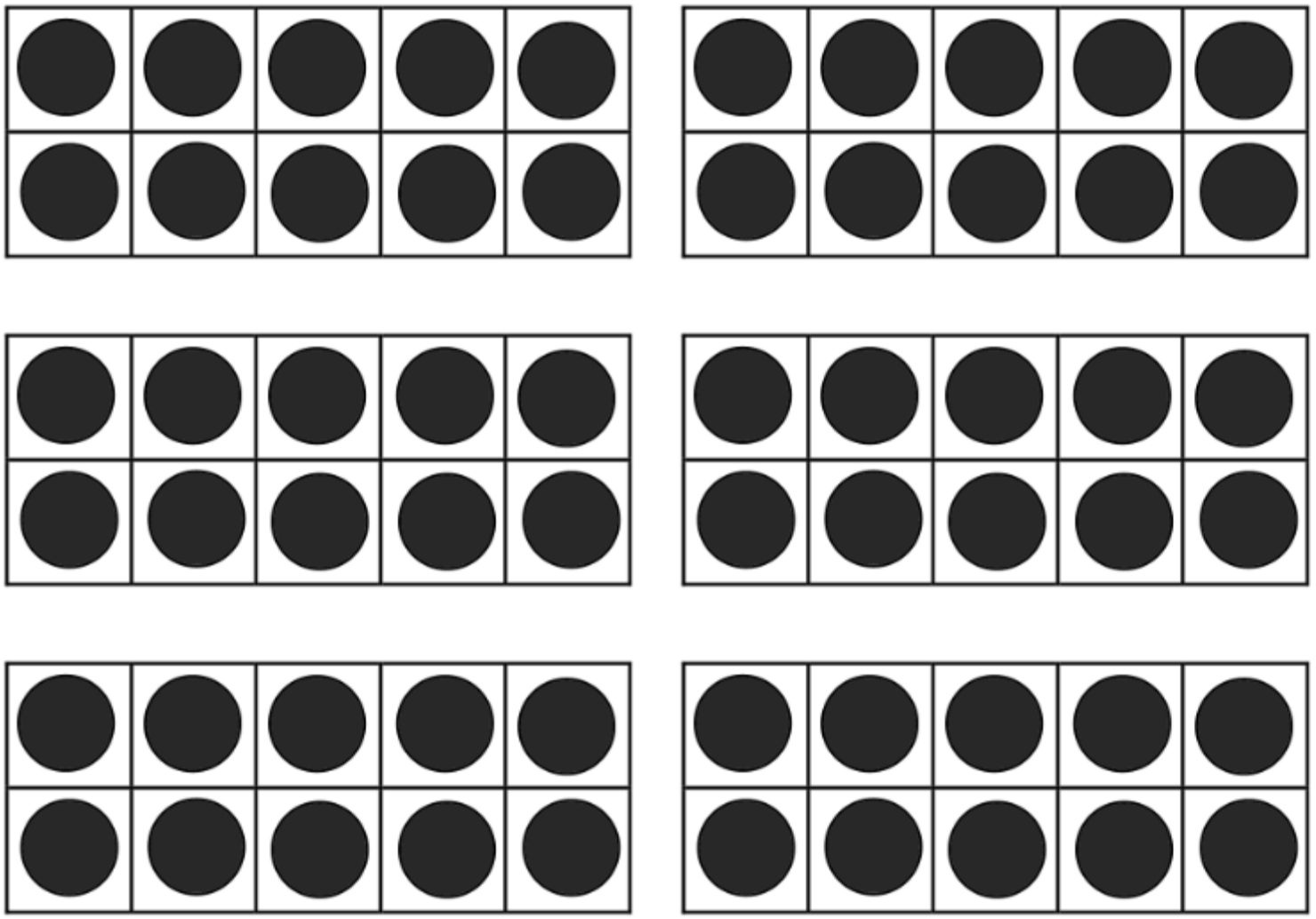

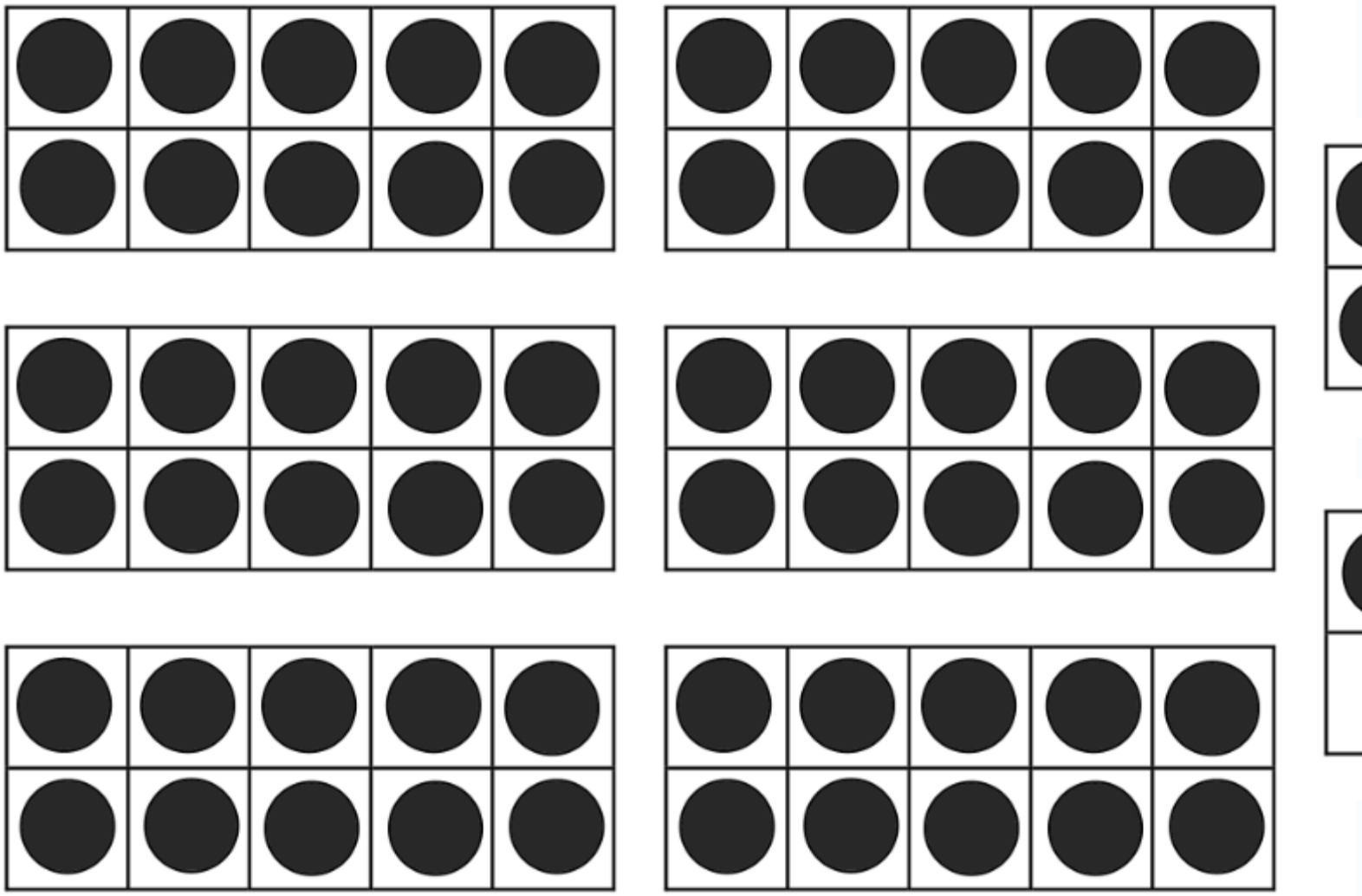

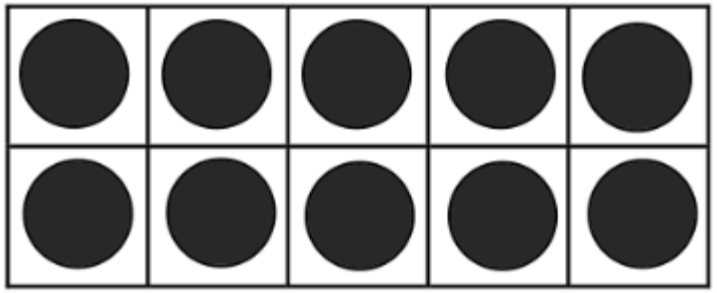

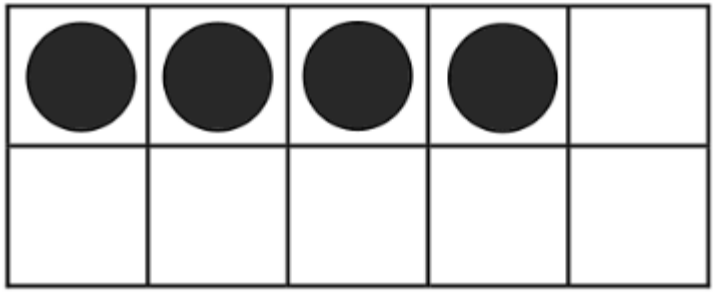

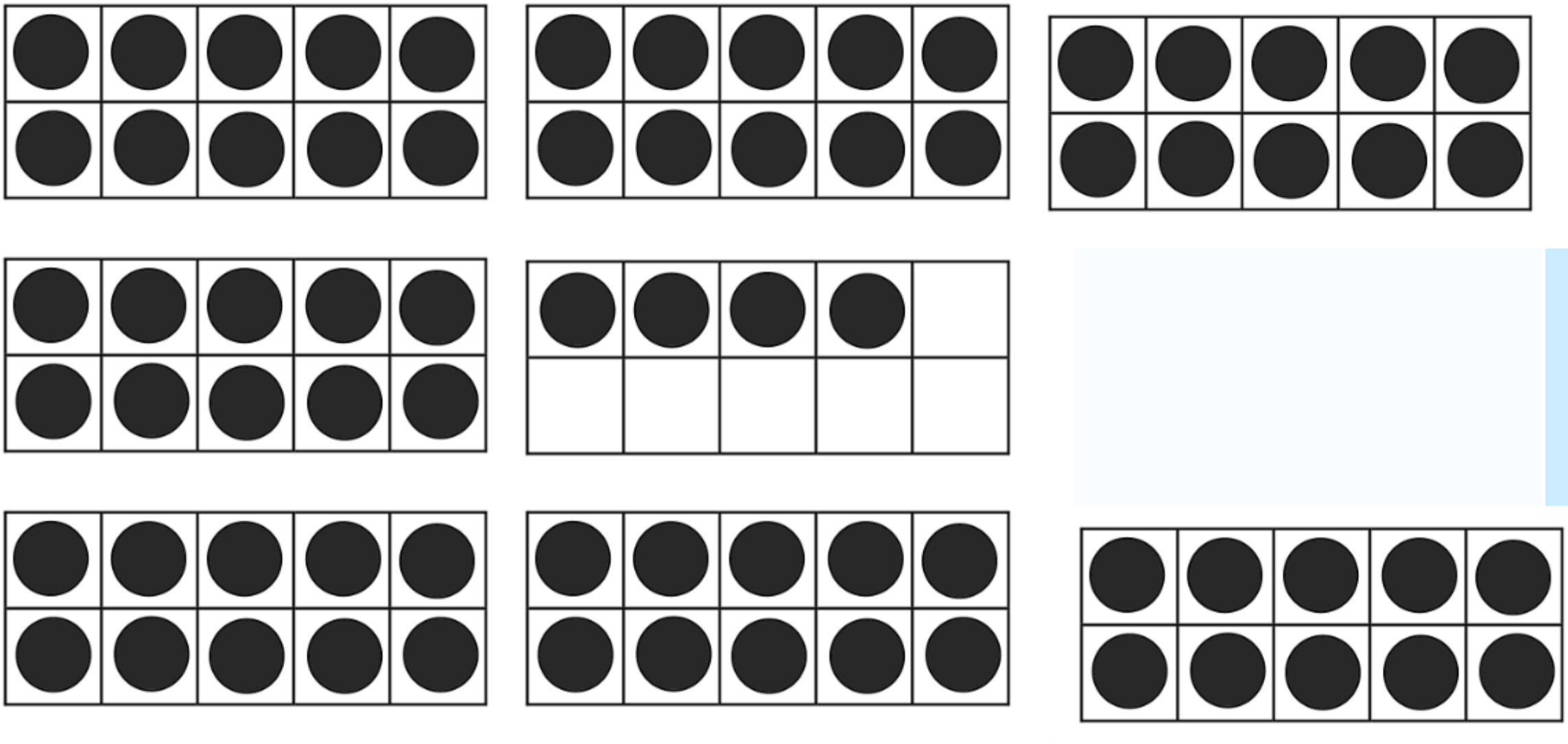

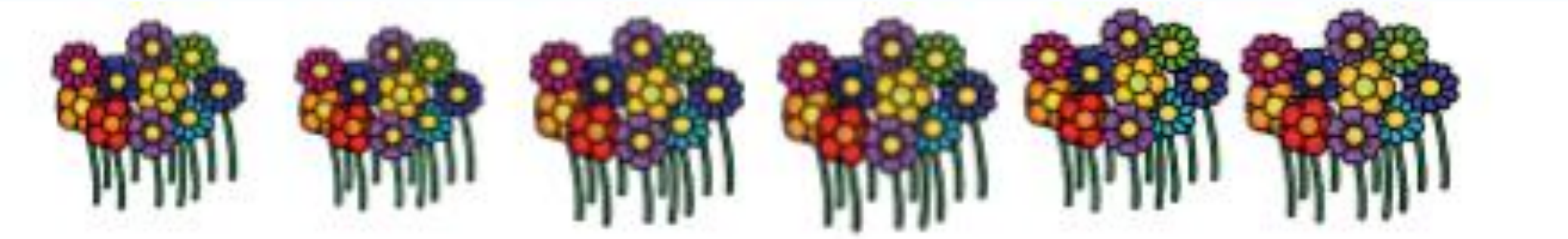

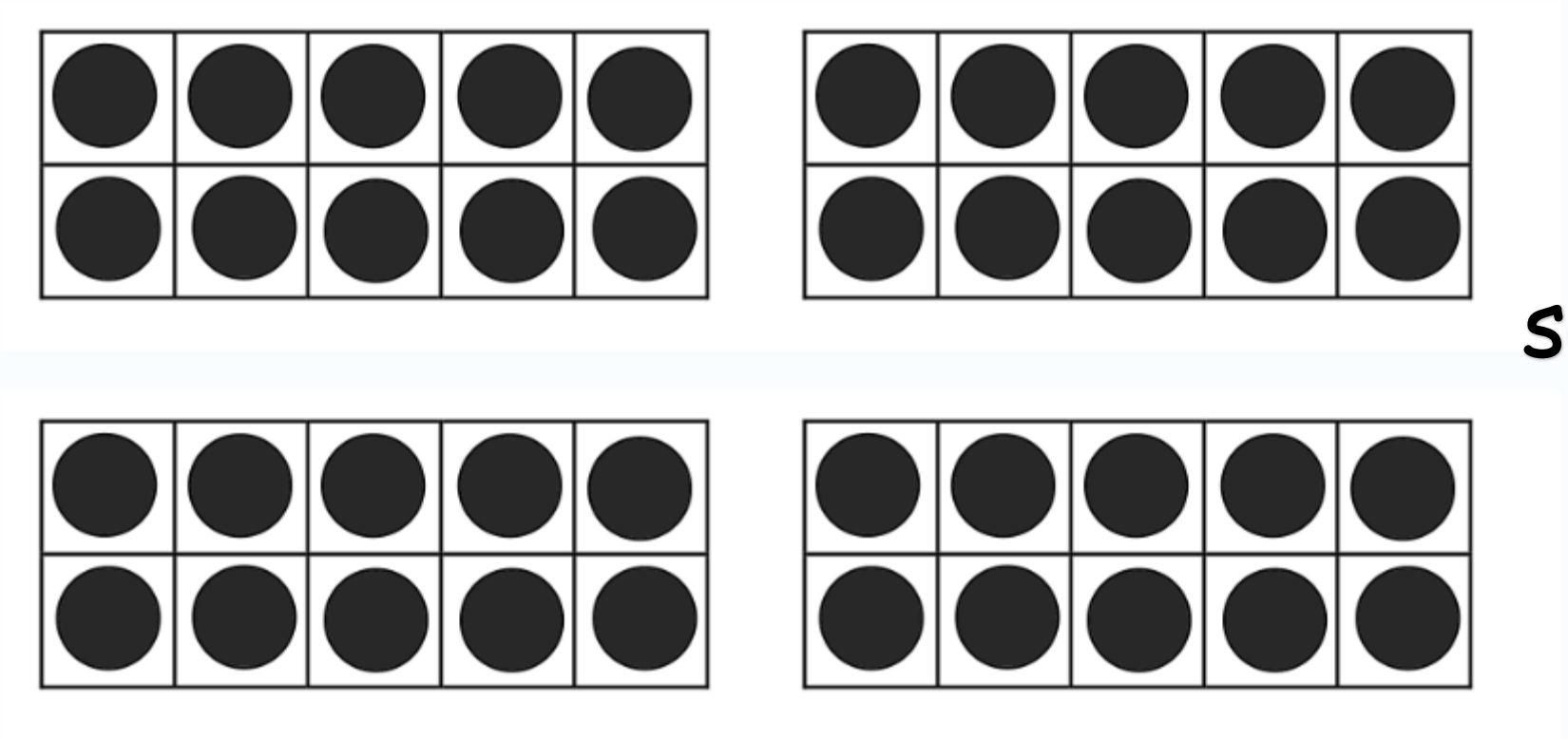

Why is it easier to count numbers to 100 using ten frames?

Is this the same number?

Circle the mistake in each sequence.

- 34, 35, 36, 38, 39
- 98, 97, 96, 95, 93
- 78, 79, 18, 81, 82

https://www.topmarks.co.uk/learning-to-count/helicopter-rescue