LO: to add equal groups.

What does equal mean?

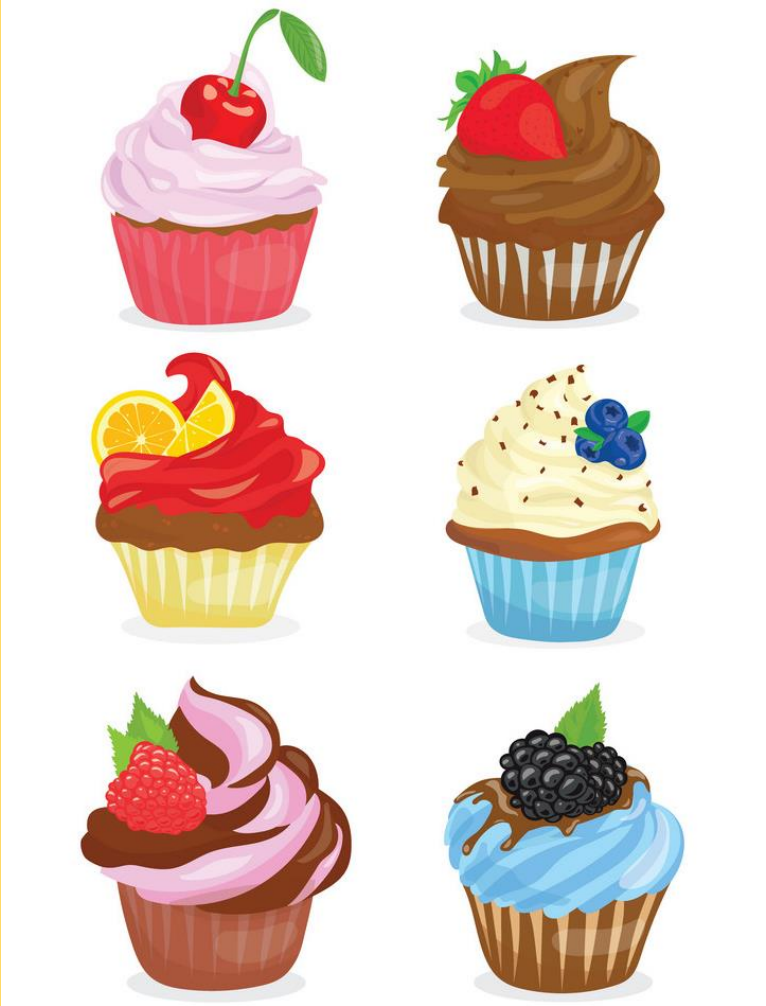

What is a group?

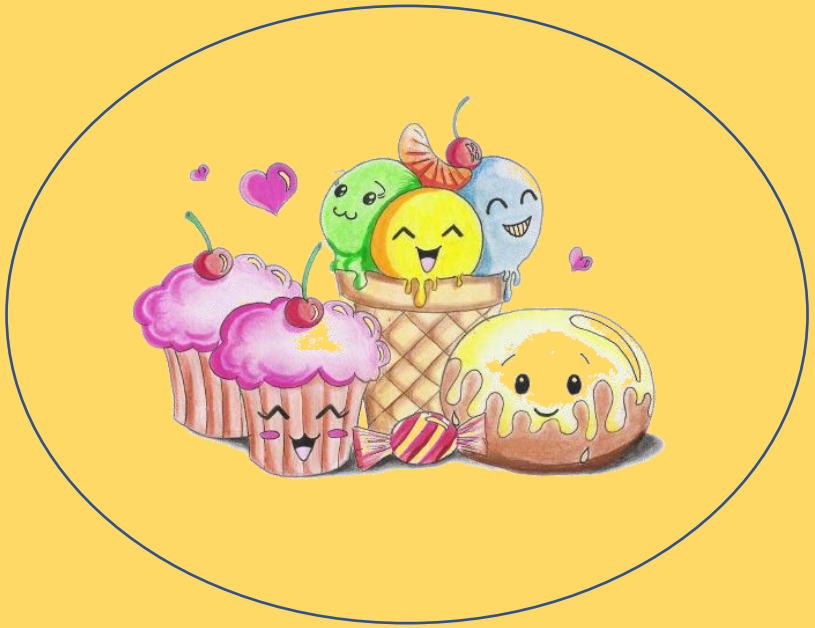

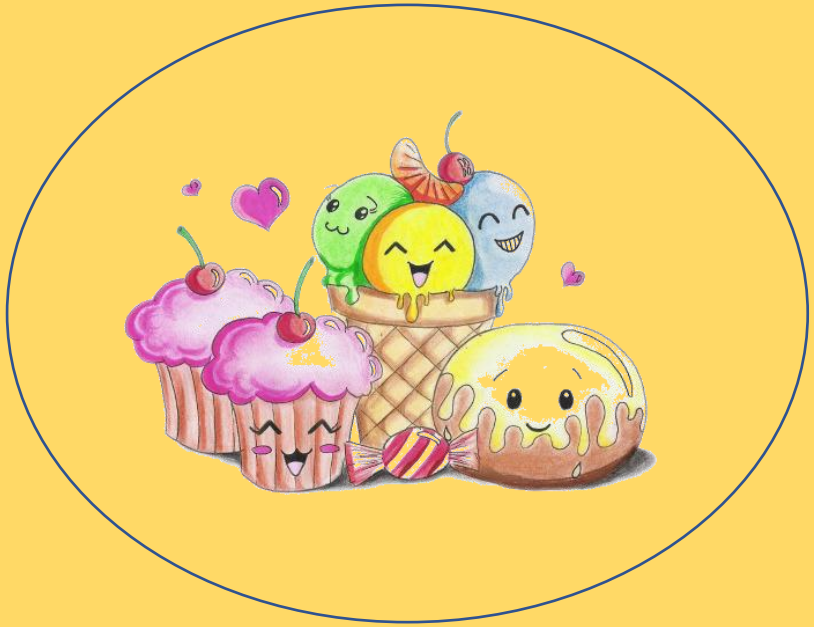

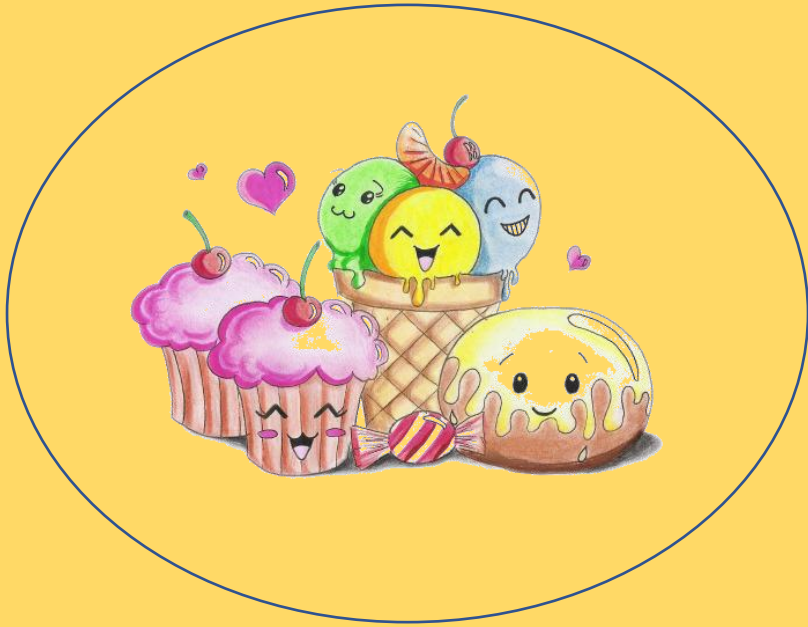

How many is in each group?

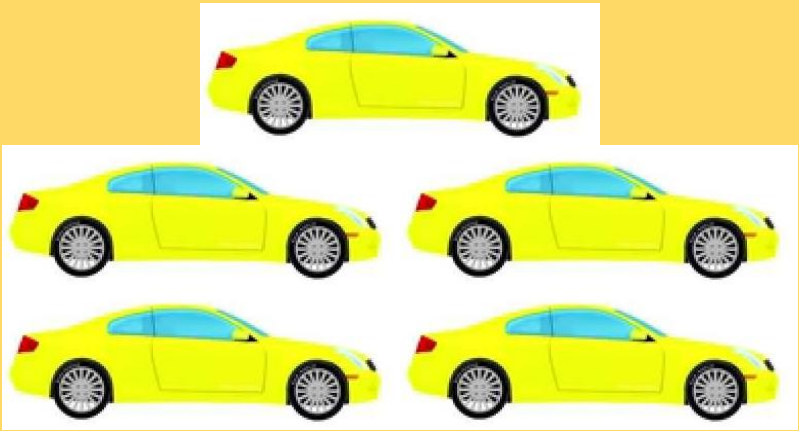

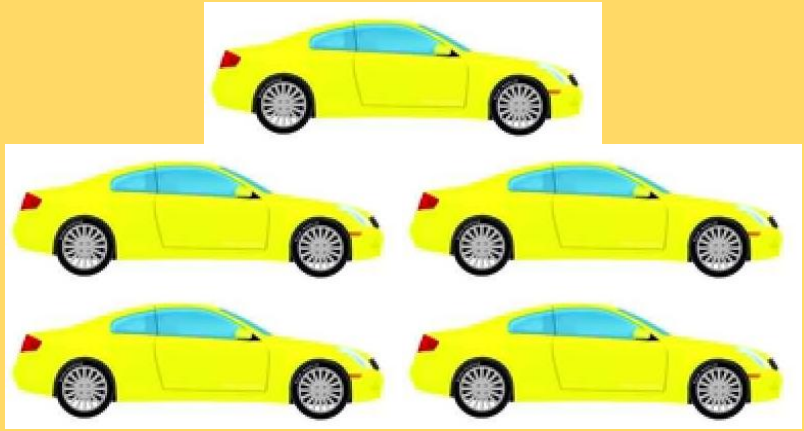

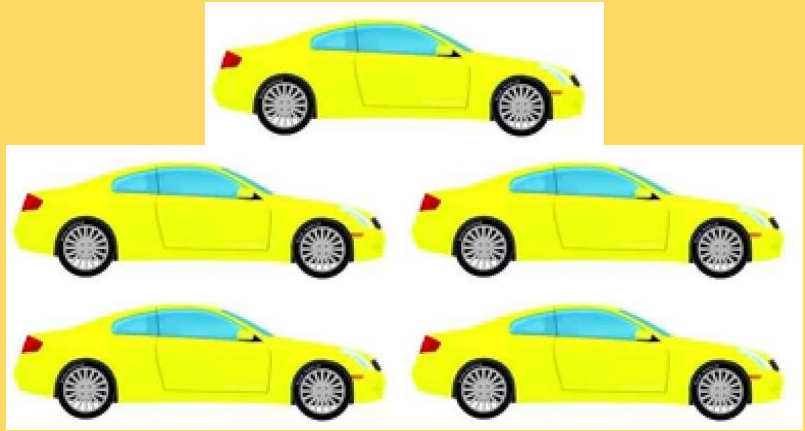

How many groups of how many cars?

_____ groups of _____ cars.

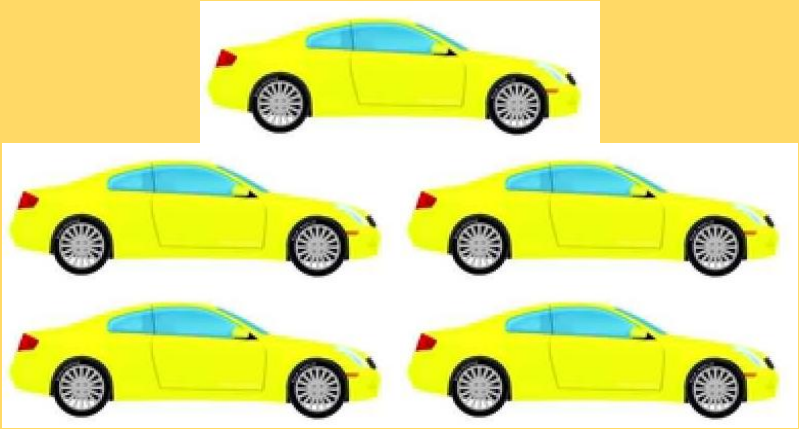

5

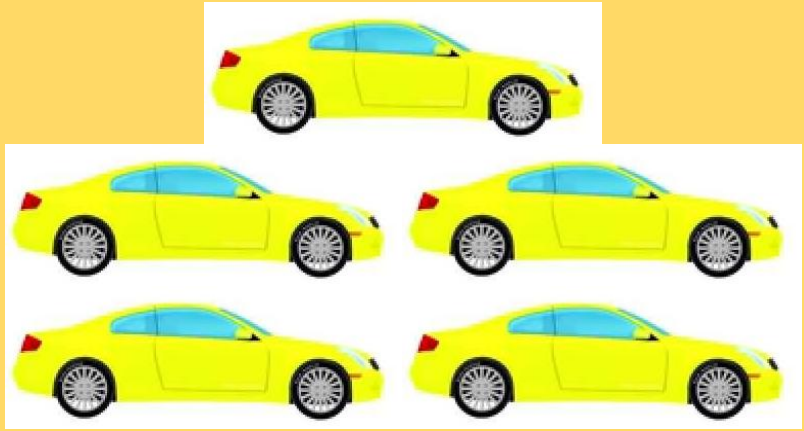

5

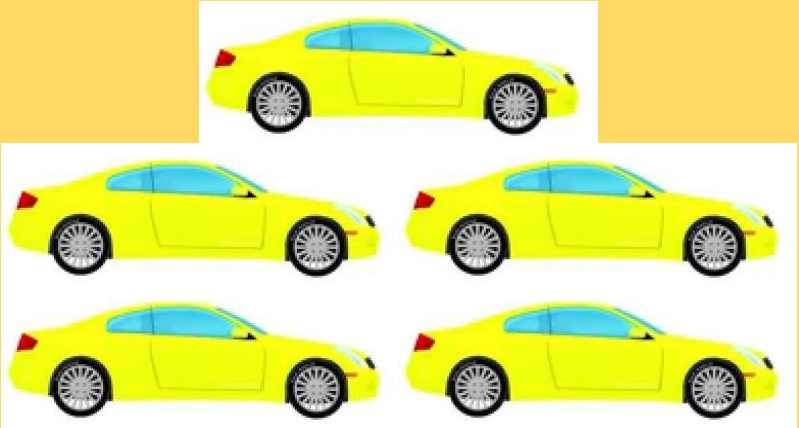

5

What is our number sentence?

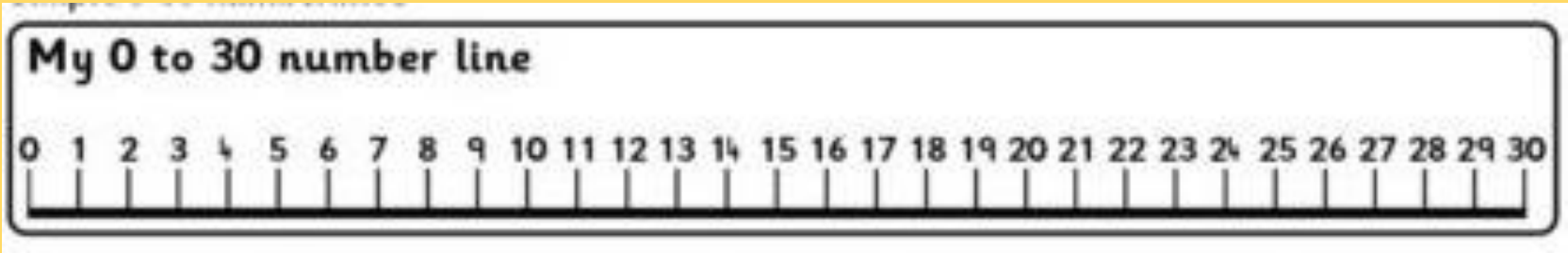

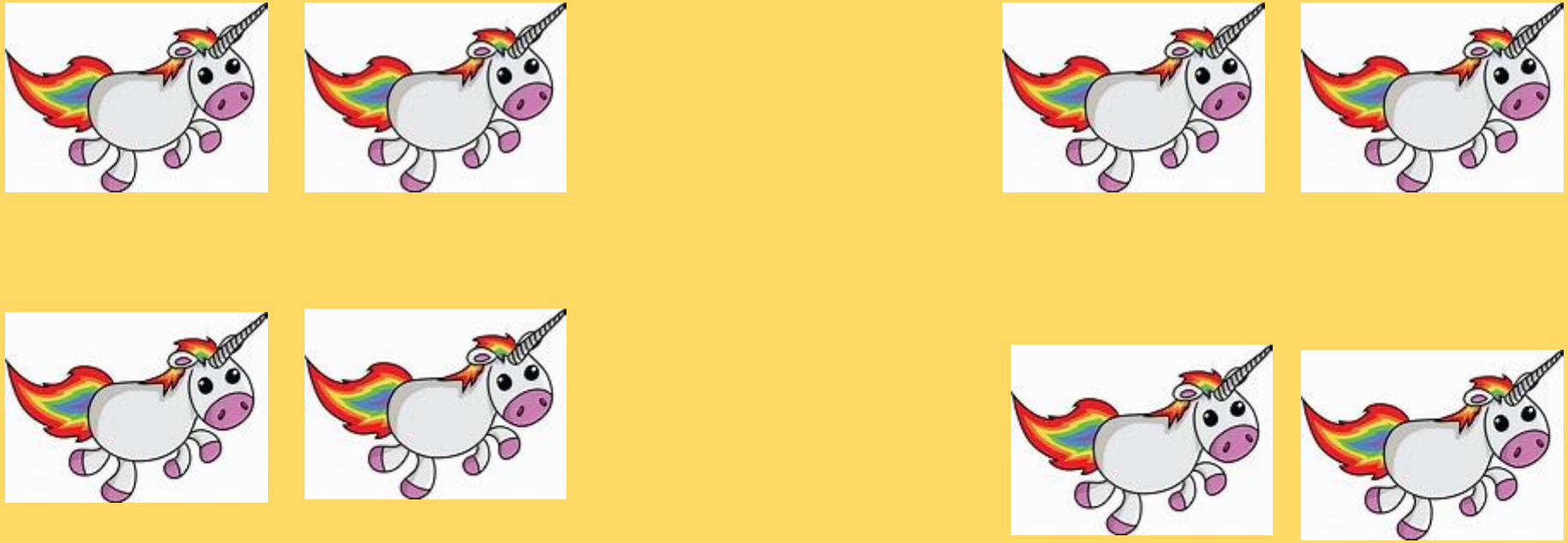

3 groups of 5 cars is the same as 15.

What is our number sentence?

__ groups of __ unicorns is the same as __.

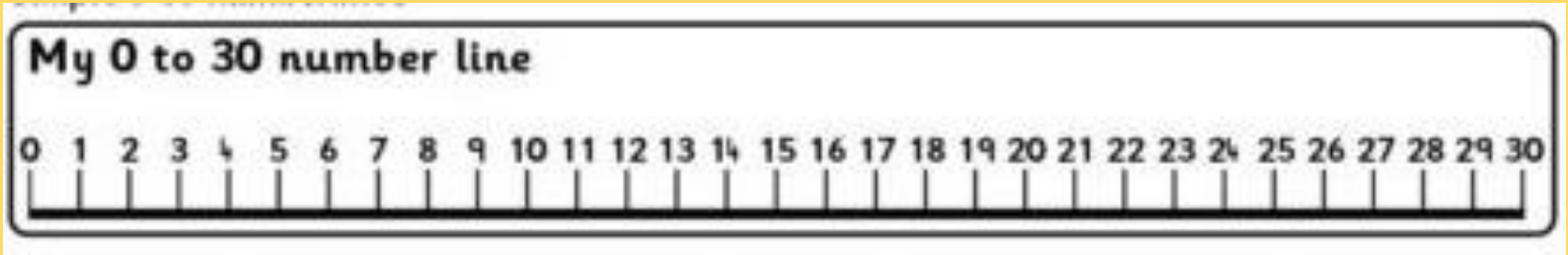

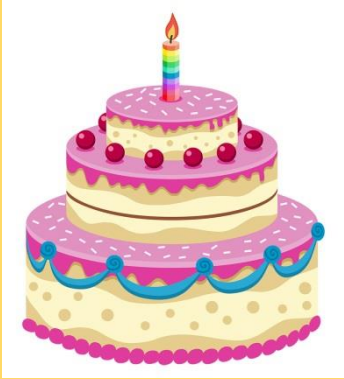
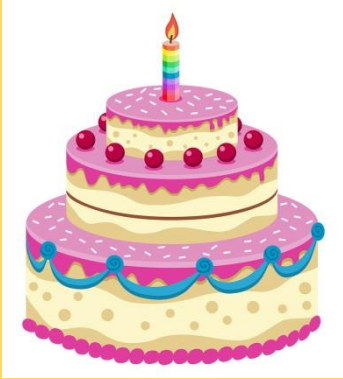
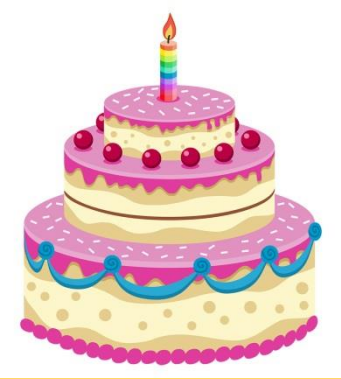
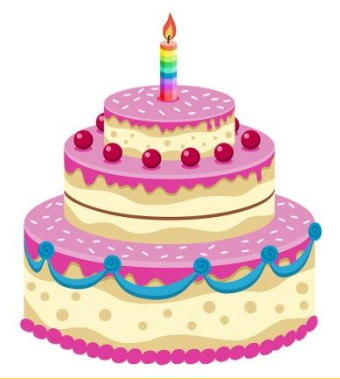
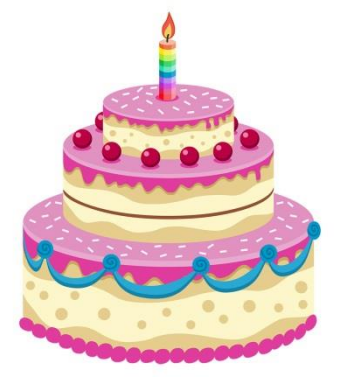
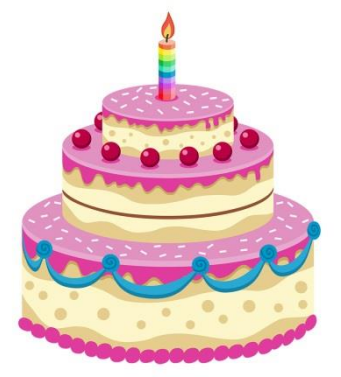

How many apples are there? Complete the sentences.

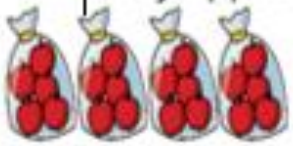

5 + 5 + 5 + 5 = ____

There are ____ apples.

There are ____ groups of ____ apples which is equivalent to ____

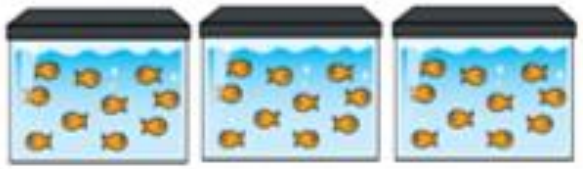

How many fish are there?

Complete the sentences and the number line.

____ + ____ + ____ = ____

There are ____ fish.

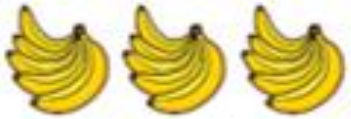

Gavin is counting bananas.

3 + 5 = 8

Can you spot his mistake?

_____

_____

_____

_____

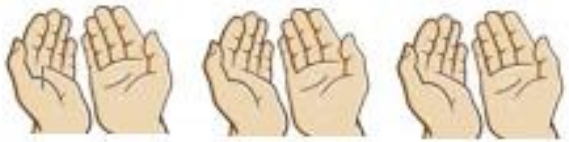

Hands

\+ + =

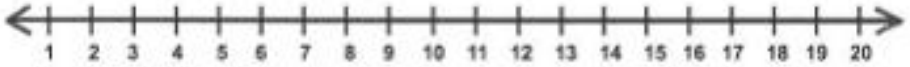
1 2 3 4 5 6 7 8 9 10 11 12 13 14 15 16 17 18 19 20

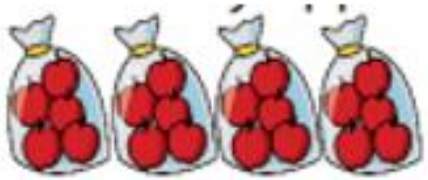

\+ + + =

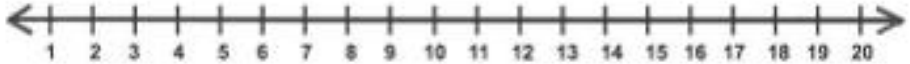
1 2 3 4 5 6 7 8 9 10 11 12 13 14 15 16 17 18 19 20

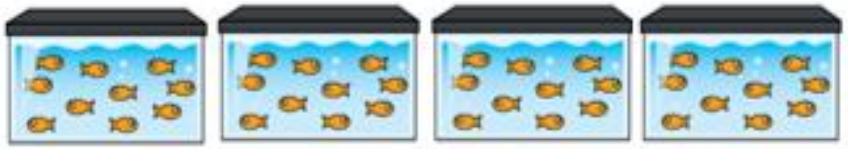

Tania and Suzie are making equal groups of bread.

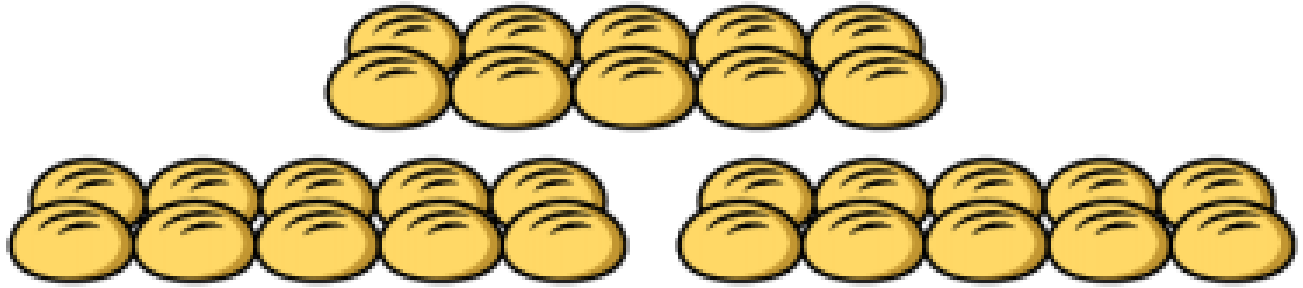

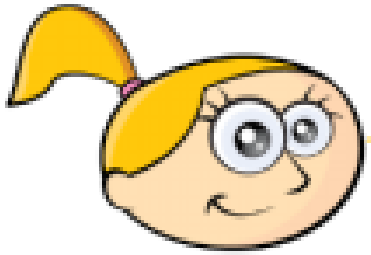

We need one more group to make 40

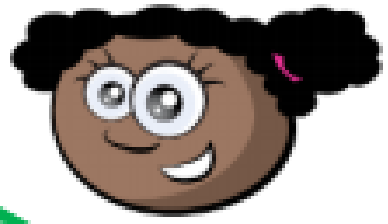

Tania

We need 10 more to make 40

Suzie

Who do you agree with? Explain why.