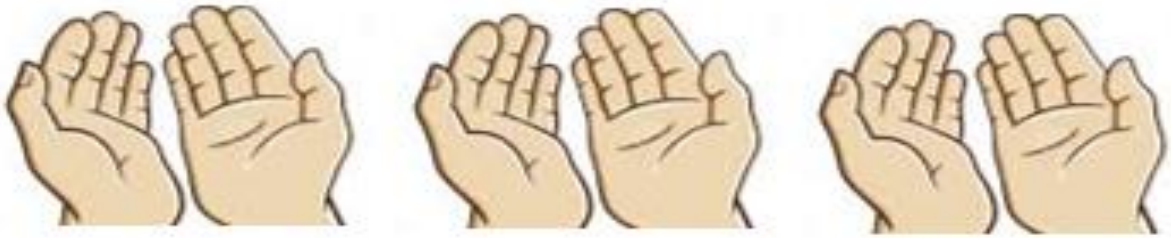

Hands

\+ + =

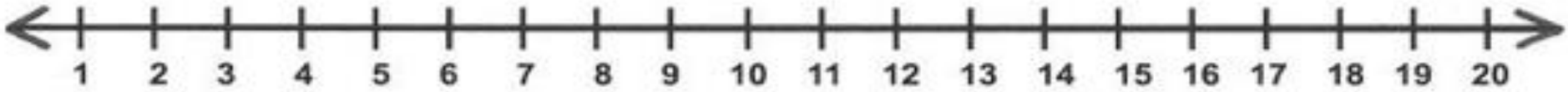
1 2 3 4 5 6 7 8 9 10 11 12 13 14 15 16 17 18 19 20

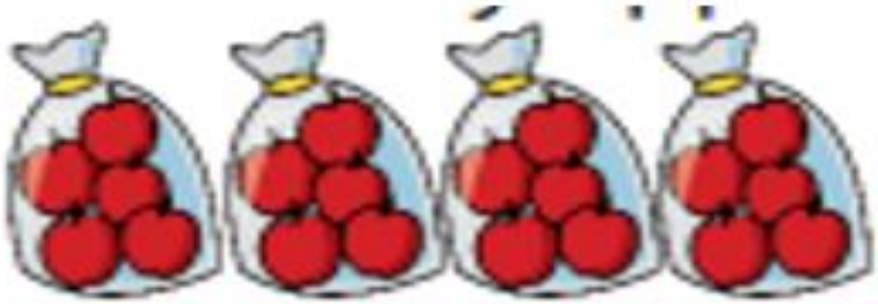

\+ + + =

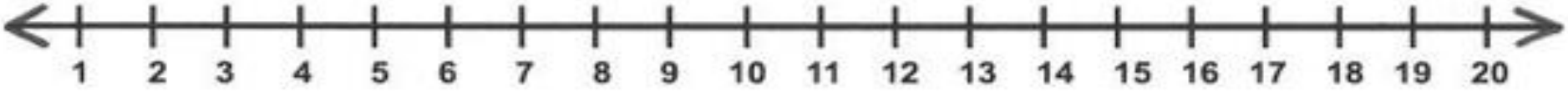
1 2 3 4 5 6 7 8 9 10 11 12 13 14 15 16 17 18 19 20

How many fish are there?

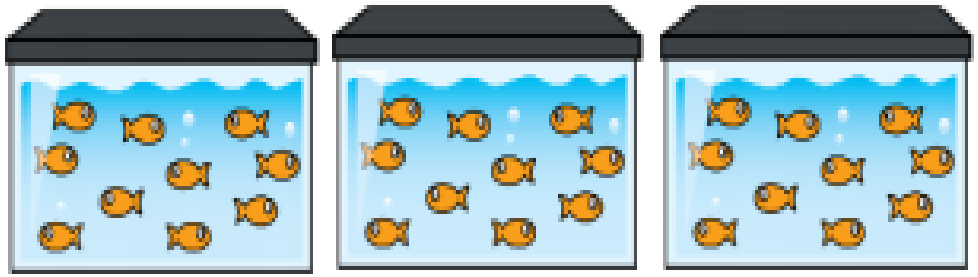

Complete the sentences and the number line.

___ + ___ + ___ = ___

There are ____ fish.

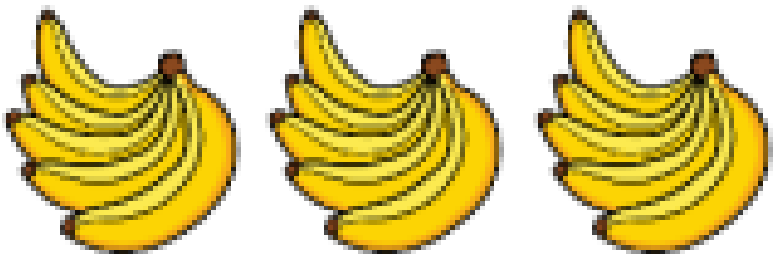

Gavin is counting bananas.

3 + 5 = 8

Can you spot his mistake?