LO: to be able to share equally.

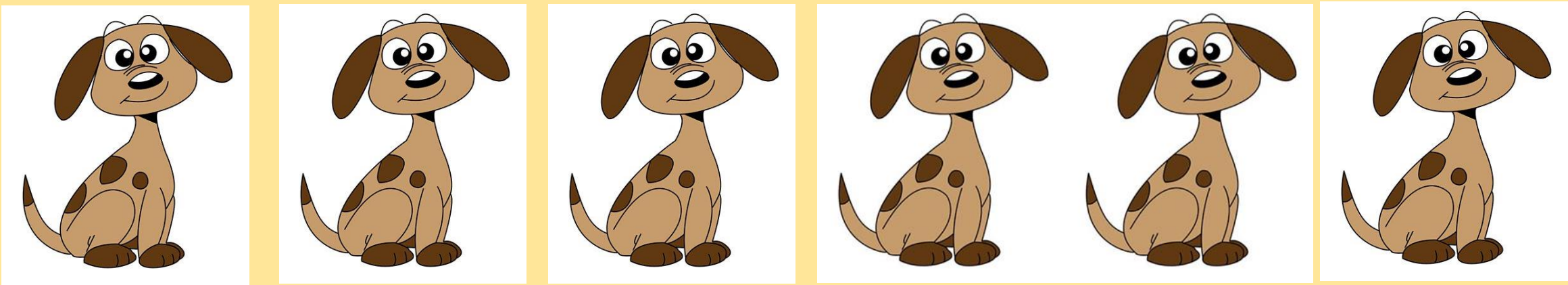

Half of 6 is___.

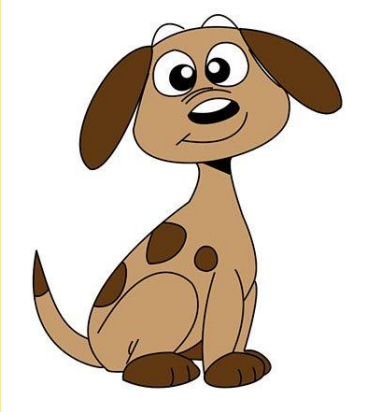
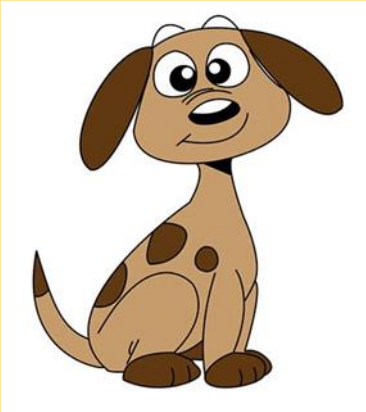
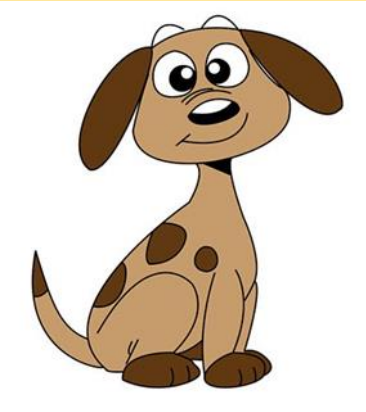
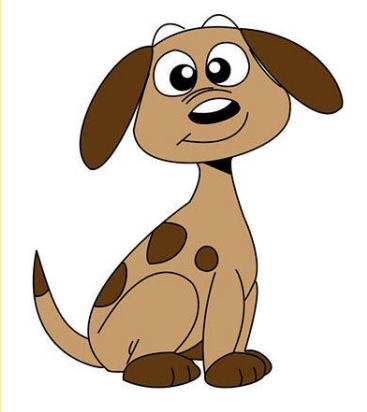

Double 4 is___.

Share the muffins equally between the two plates.
Complete the sentence

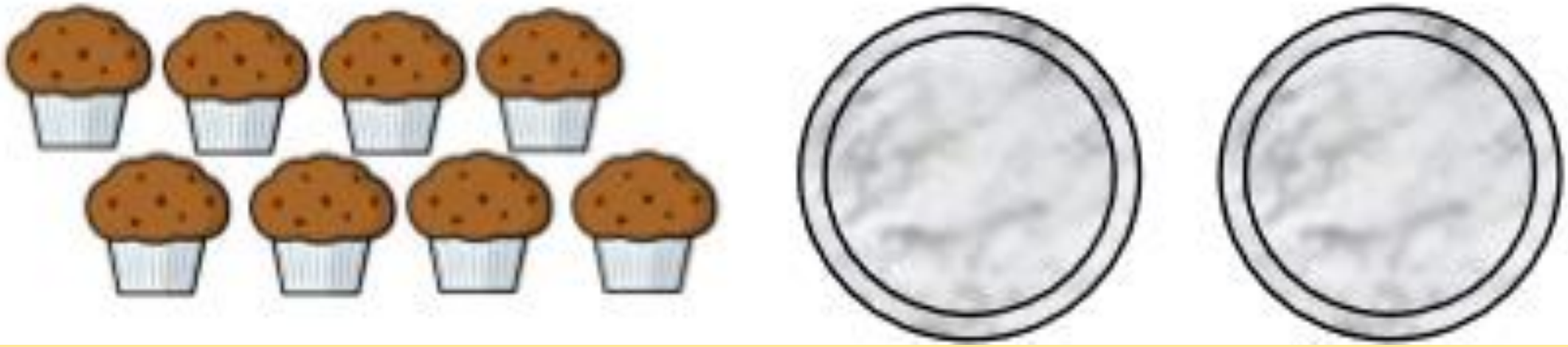

___ cakes shared equally between 2 is ___

___ cakes equally shared between 5 plates is__.

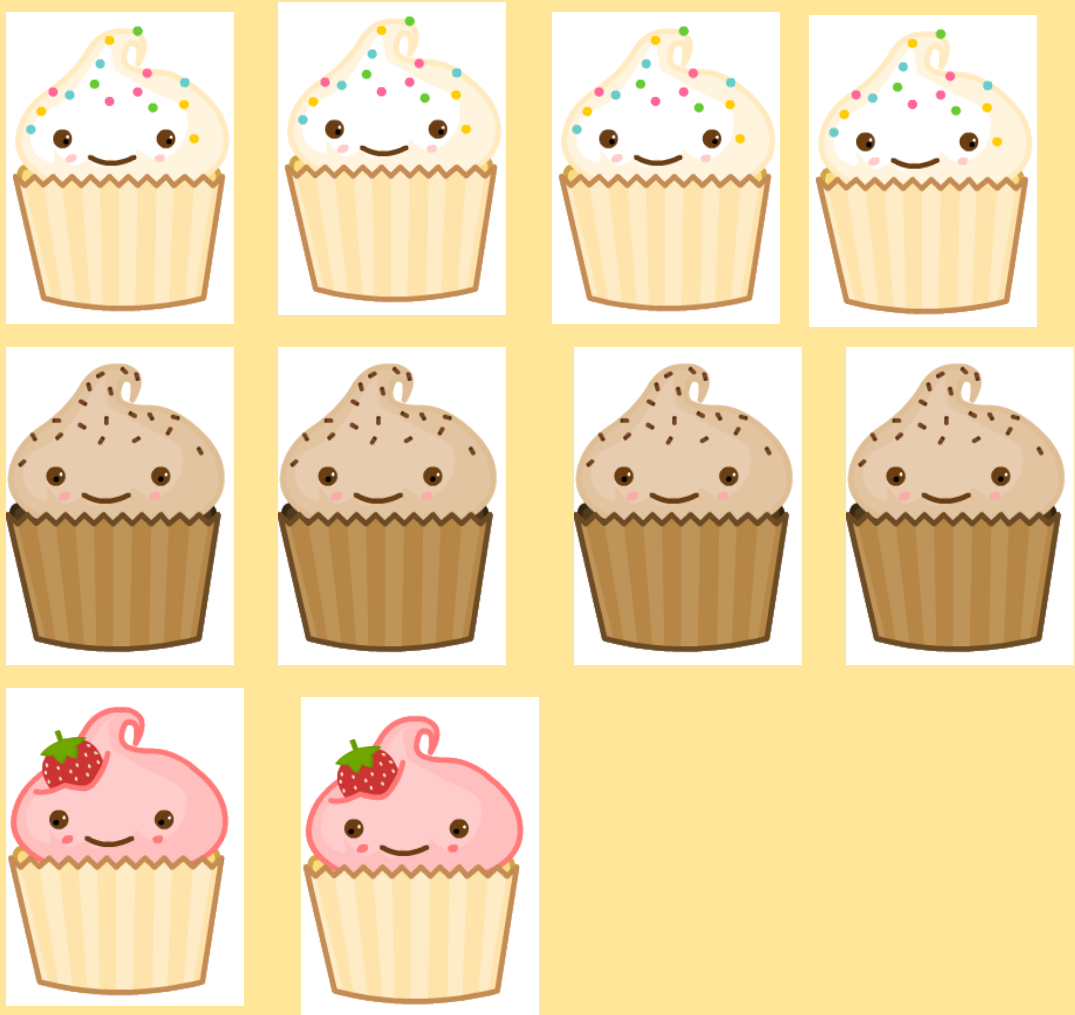

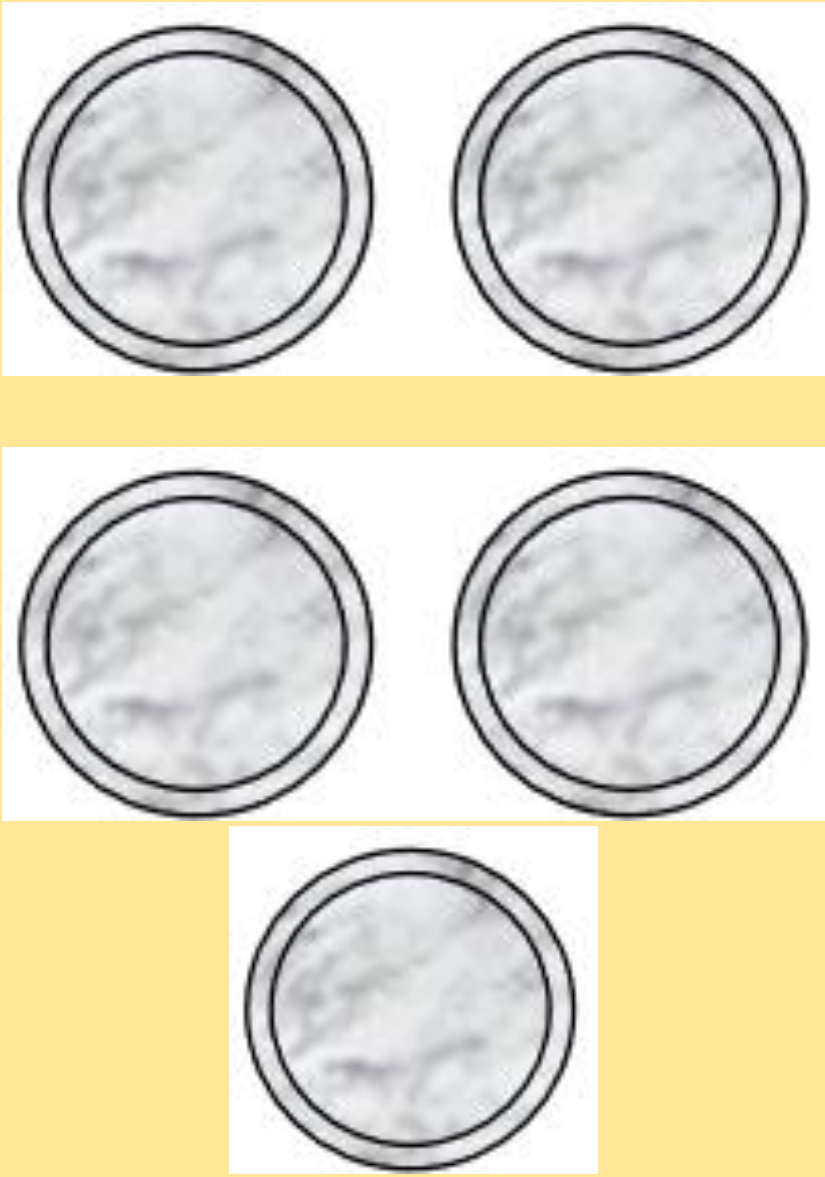

Tim has 16 bananas.
He shares them equally between two boxes.
Represent and solve the problem.

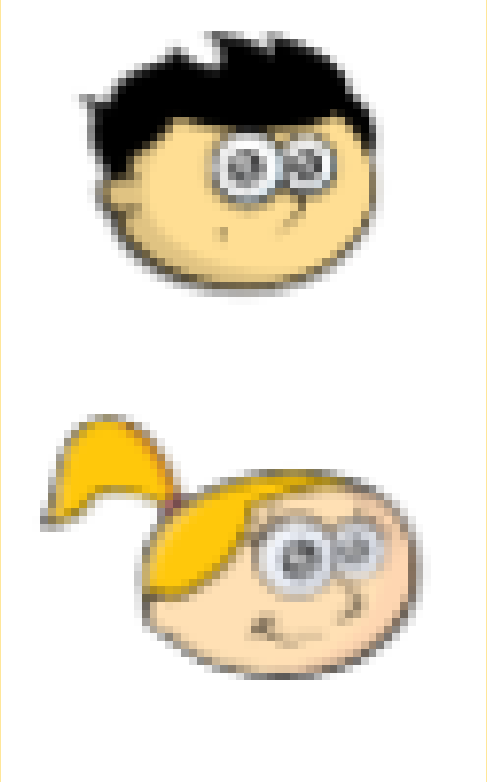

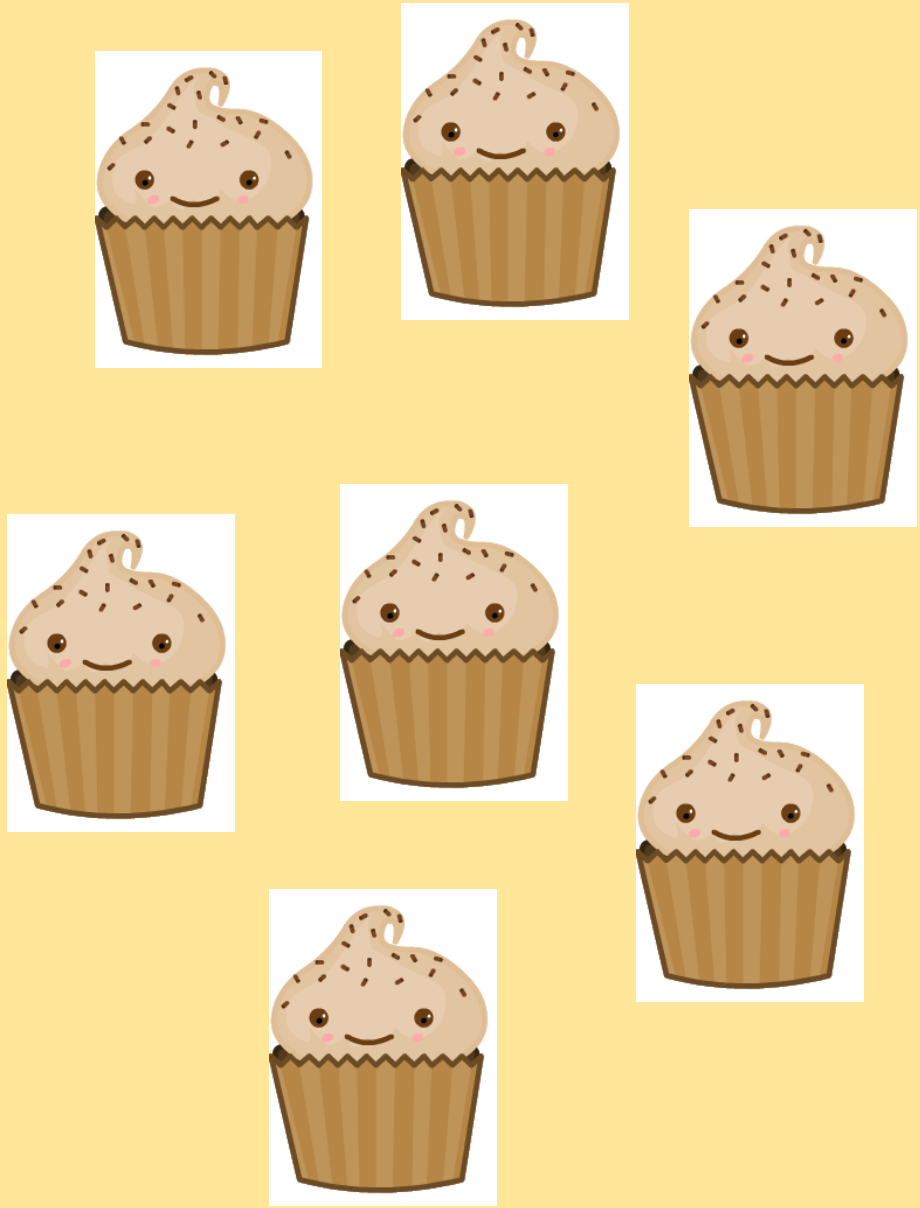

Katie and Dan made cupcakes.
They want to share the cupcakes so they have the same each.
Can you share the cupcakes to make it fair?